Lesson 4: Key Signatures

Activity Sheet

Using the answer sheet from Lesson 1, write the number of sharp notes in the key, the number of flat notes in the key, a count of sharps and flats and the number of sharps or flats used for the resulting notation for each key. C# and Bb has been completed for you as a guide.

Key of	Sharp Notes in Key	Flats notes in Key	Total Number of Sharps	Total Number of Flat Notes	Resulting Key Notation?	Written Notation
C						
C#	C#, F#	Eb, Ab, Bb	2	3	5 Flats	
D						
Eb						
E						
F						
F#						

G						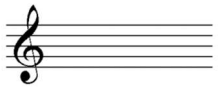
Ab						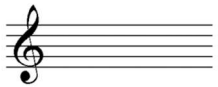
A						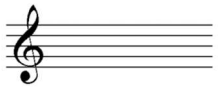
Bb	NONE	Bb, Eb	0	2	2 Flats	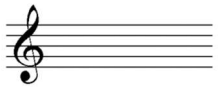
B						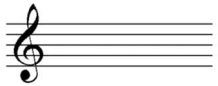

Since there are more flats than sharps, we will use flats to identify the key.

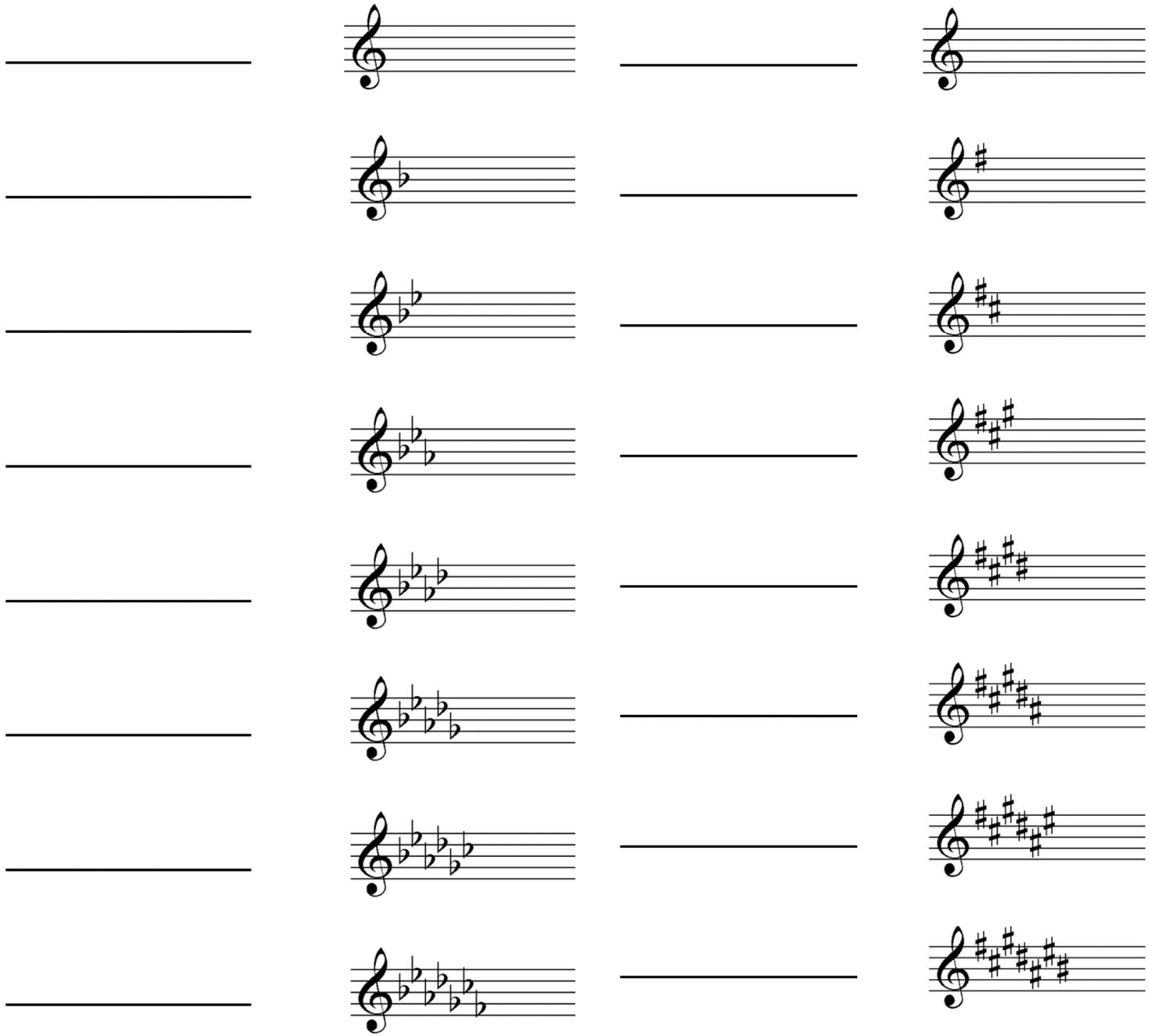

Name these key signatures..

Write these Key Signatures.

G♭ Major / E♭ minor

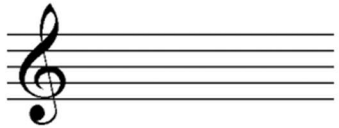

C Major / A minor

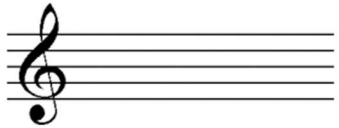

B Major / G# minor

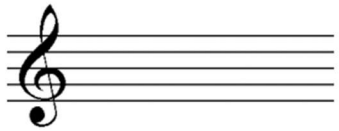

C# Major / A# minor

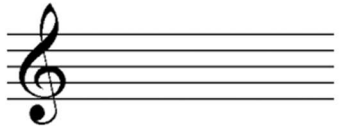

A♭ Major / F minor

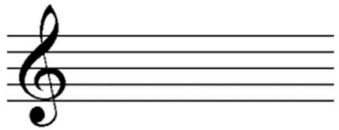

E Major / C# minor

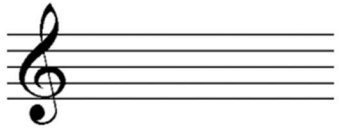

A Major / F# minor

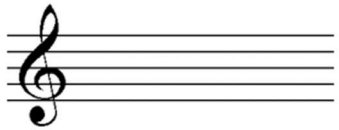

C♭ Major / A♭ minor

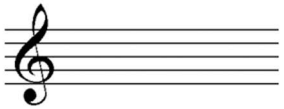

D Major / B minor

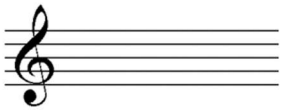

G Major / E minor

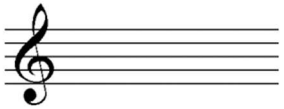

F Major / D minor

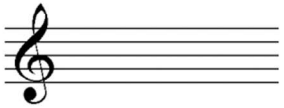

D♭ Major / B♭ minor

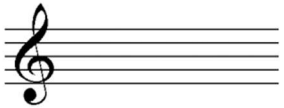

B♭ Major / G minor

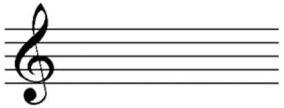

F# Major / D# minor

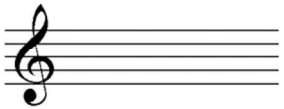

E♭ Major / C minor

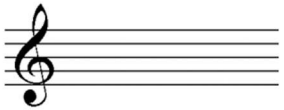

List 10 of your favorite hymns from the SDA Hymnal and write the key they are written in.

HYMN NUMBER	HYMN TITLE	KEY

Name:	
Date:	